Flashback 4

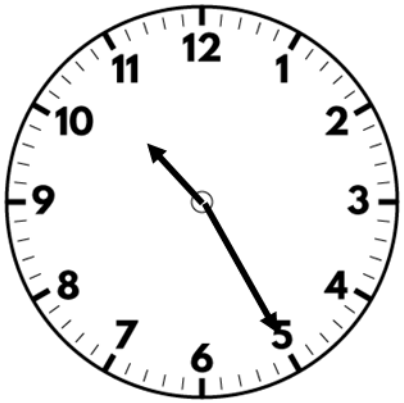

1) Work out 11 × 7

2) What is 63 ÷ 7?

3) What is nine multiplied by zero?

4)

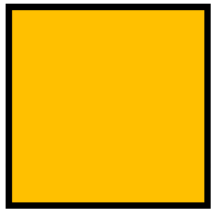

Find the perimeter of the square.

4 cm

White Rose Maths

Flashback 4

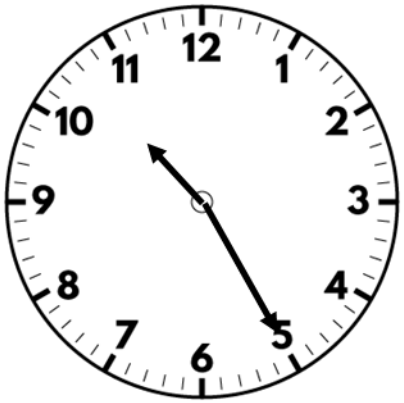

1) Work out 11 × 7 77

2) What is 63 ÷ 7? 9

3) What is nine multiplied by zero? 0

4)

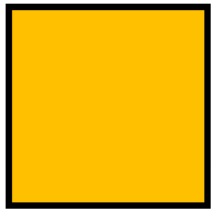

Find the perimeter of the square. 16 cm

4 cm

White Rose Maths